GeoGrid Quiz: *Identify the Country from the outline and flag colours, name the capital and suggest the grid reference for the capital location*

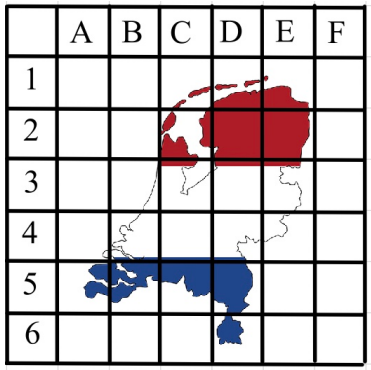

Country

_____

Capital City

_____

Capital Grid Ref: ___

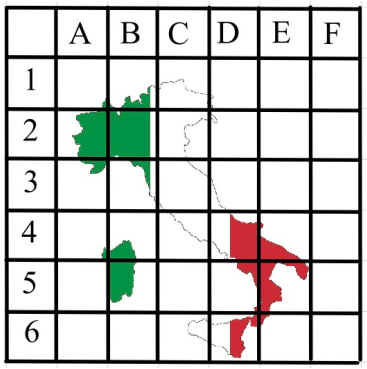

Country

_____

Capital City

_____

Capital Grid Ref: ___

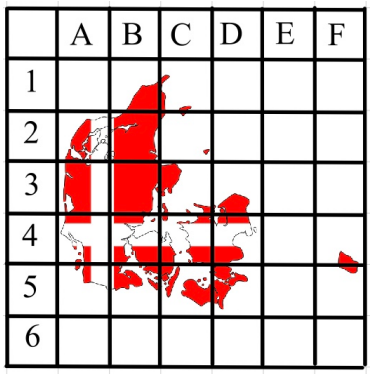

Country

_____

Capital City

_____

Capital Grid Ref: ___

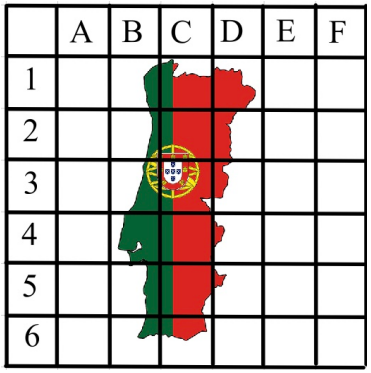

Country

_____

Capital City

_____

Capital Grid Ref: ___

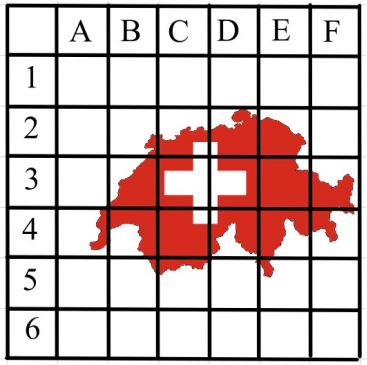

Country

_____

Capital City

_____

Capital Grid Ref: ___

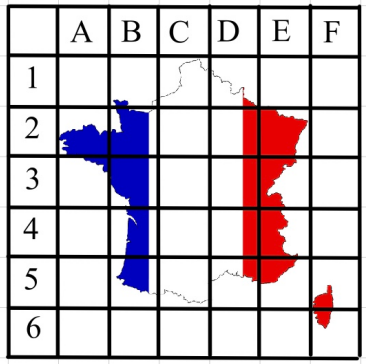

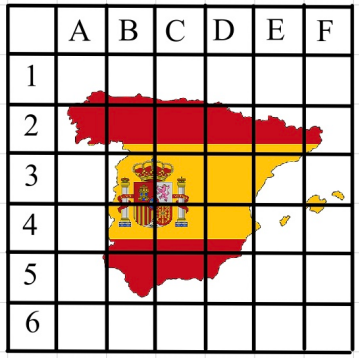

Country

_____

Capital City

_____

Capital Grid Ref: ___

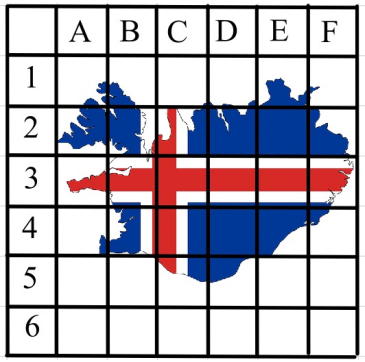

Country

_____

Capital City

_____

Capital Grid Ref: ___

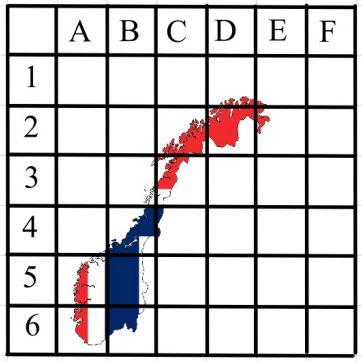

Country

_____

Capital City

_____

Capital Grid Ref: ___

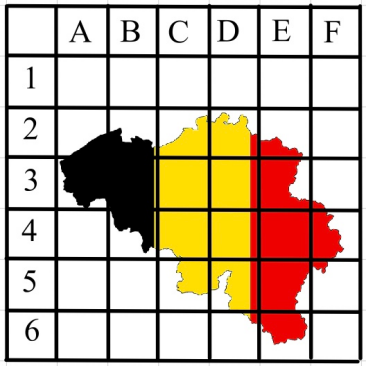

Country

_____

Capital City

_____

Capital Grid Ref: ___

Country

_____

Capital City

_____

Capital Grid Ref: ___